Name _____

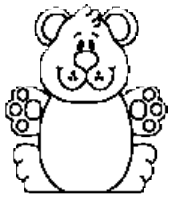

Teddy Bear math

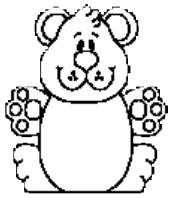

We are learning how to use tally marks to count!

	tally marks	number
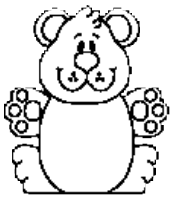		
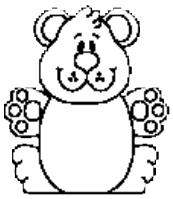		
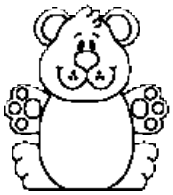		
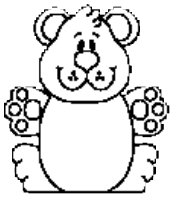		
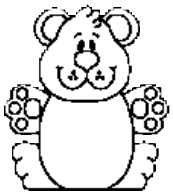		
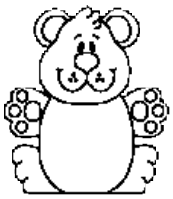		